RISPONDIAMO AD UN PO' DI DOMANDE

Iniziali cognome |___|___|___| Iniziali nome |___|___|___|

Età ____

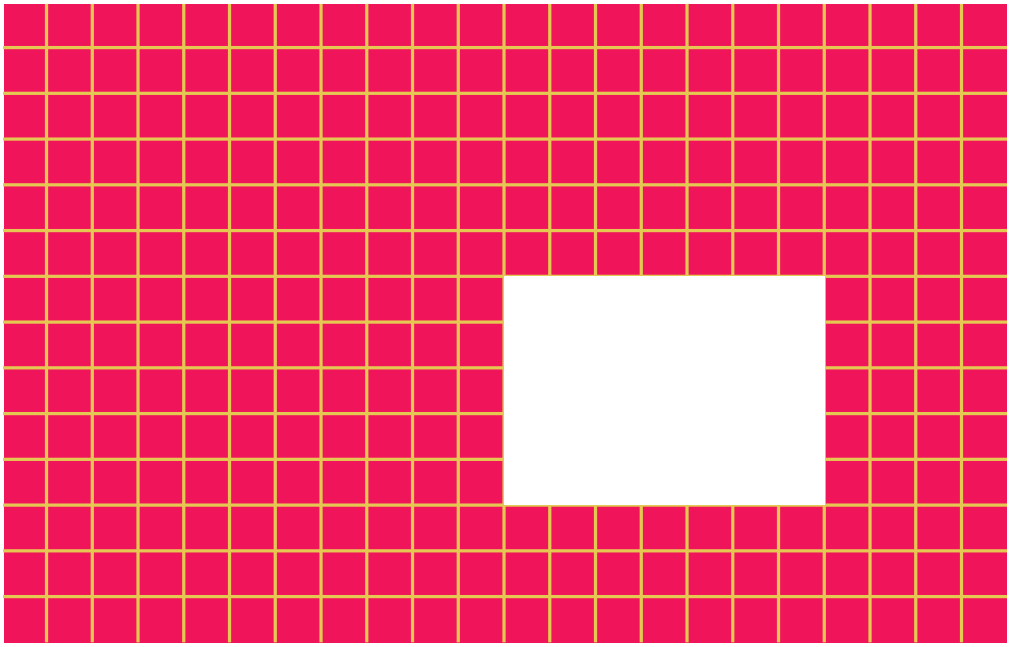

1) Cerchia il pezzo mancante da inserire nella figura di sopra.

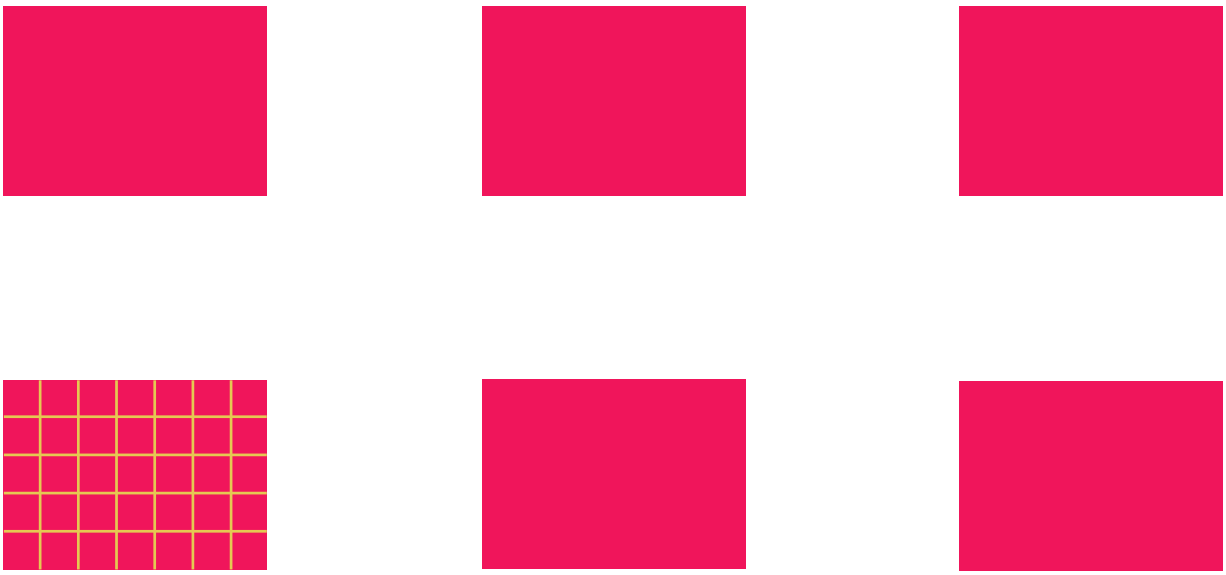

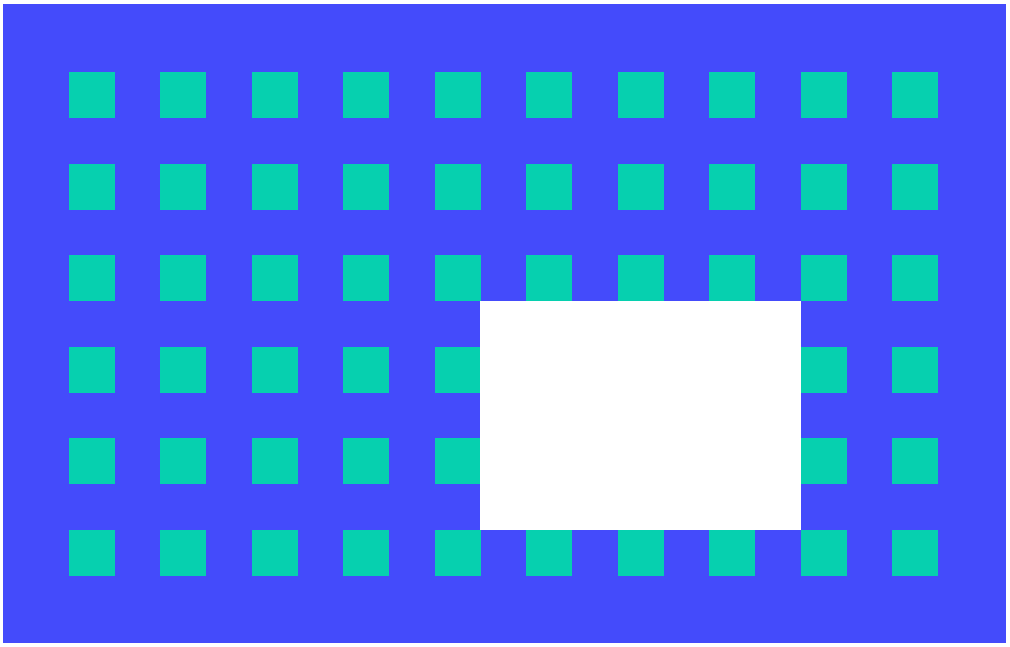

2)

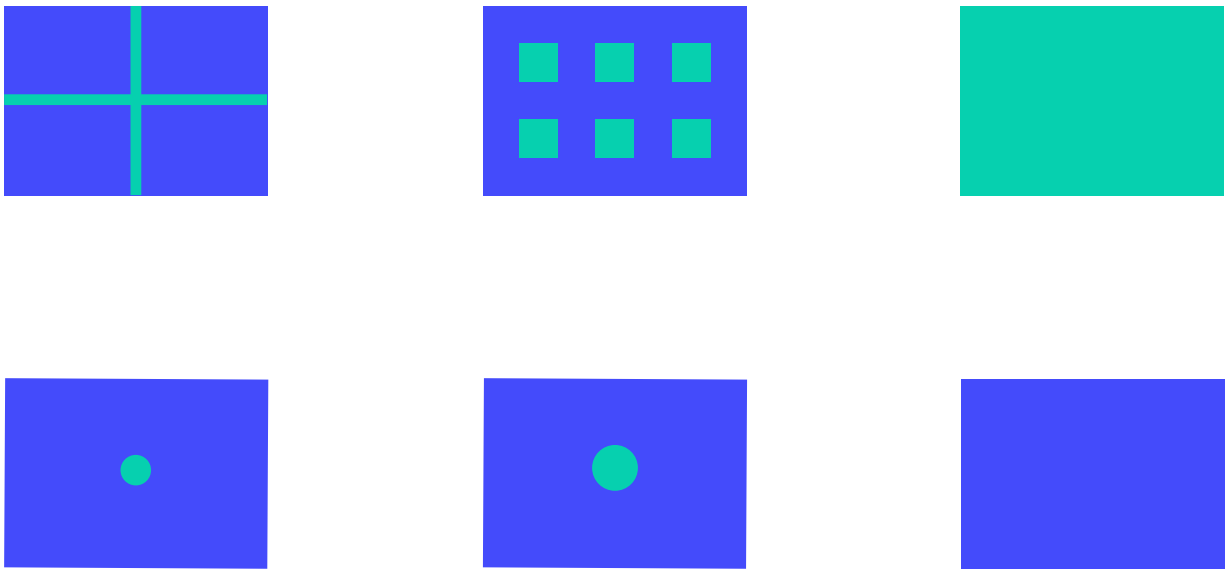

Cerchia il pezzo mancante da inserire nella figura di sopra.

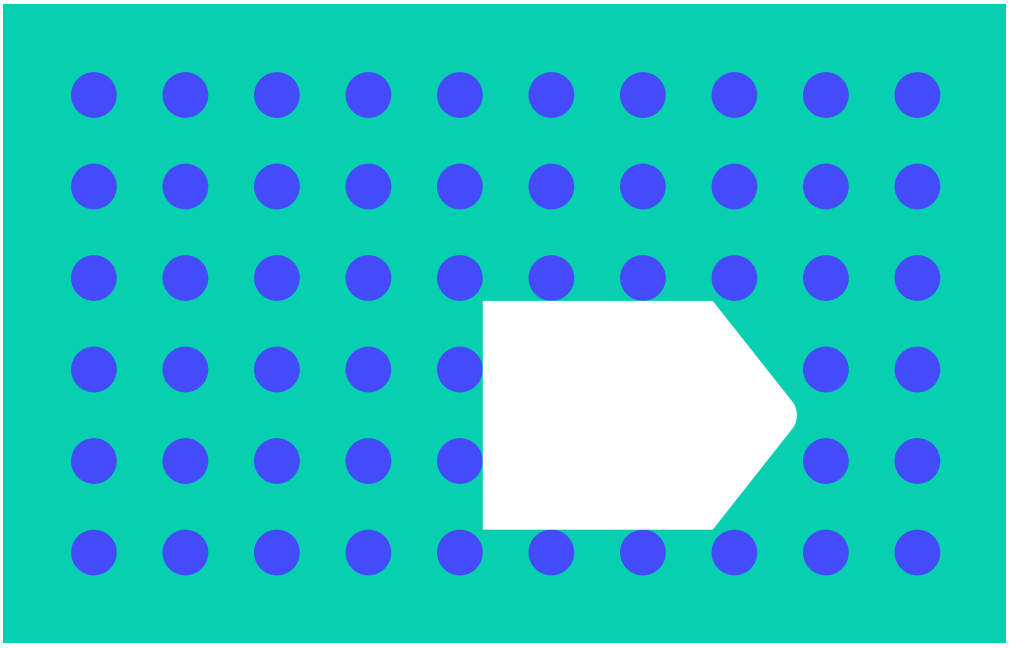

3)

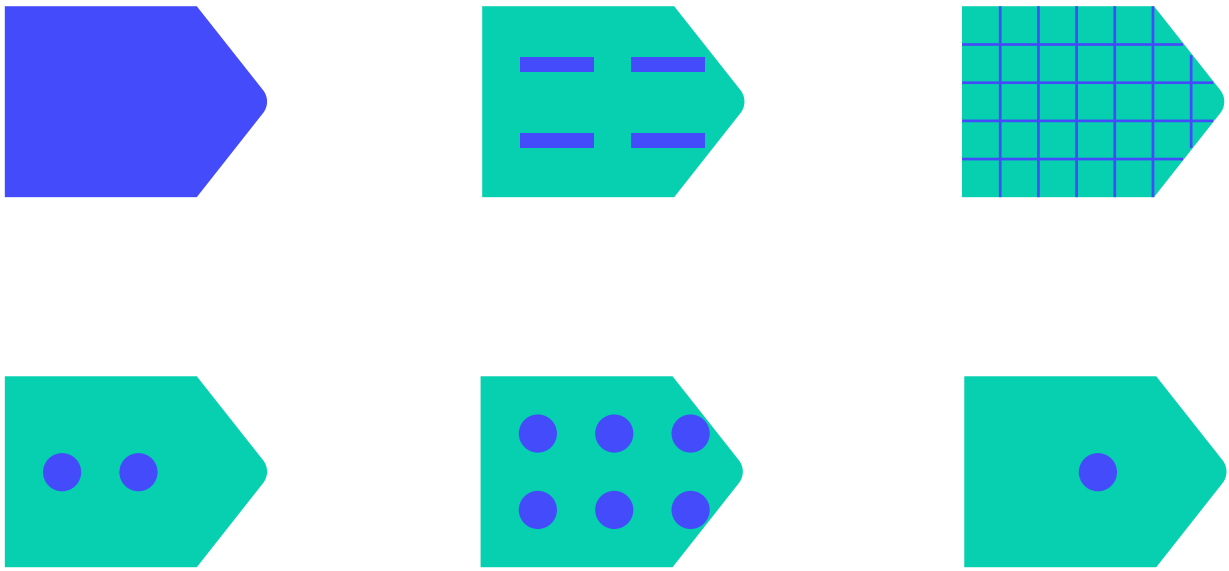

Cerchia il pezzo mancante da inserire nella figura di sopra.

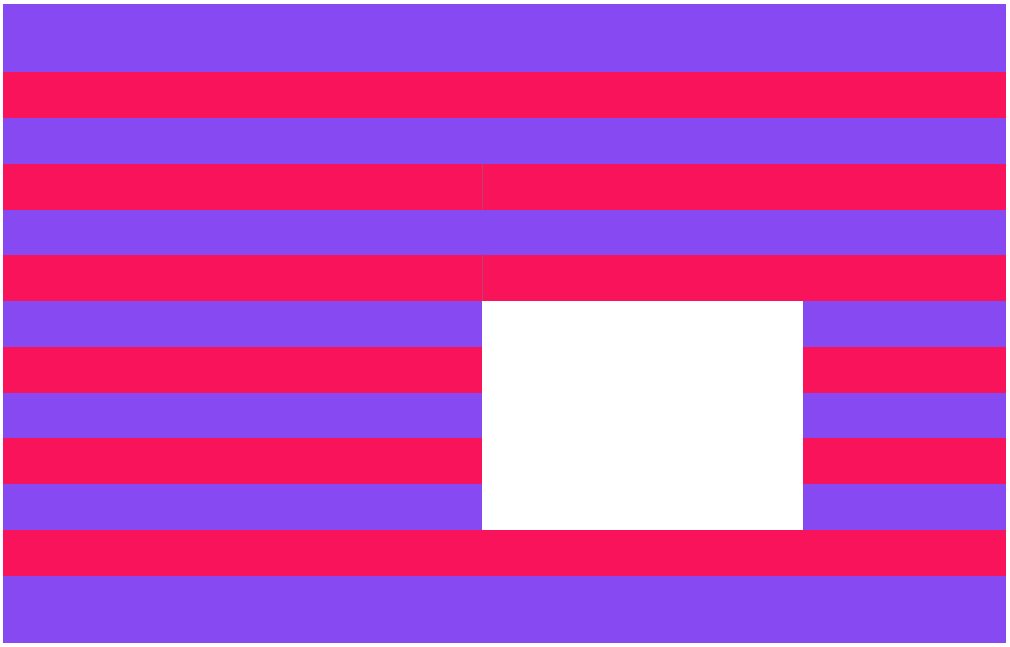

4)

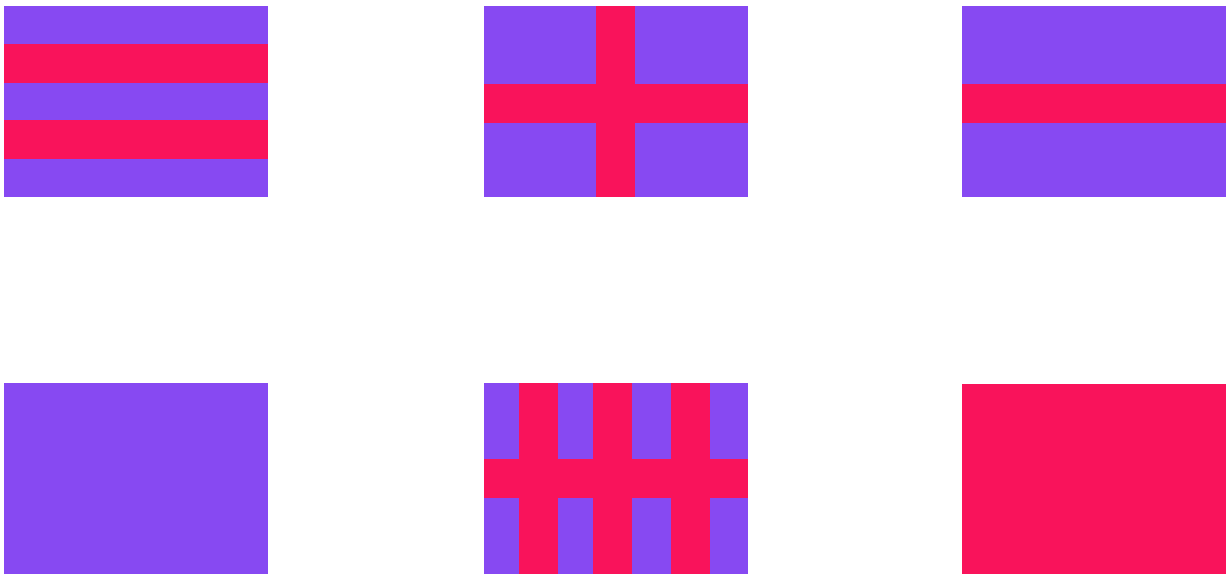

Cerchia il pezzo mancante da inserire nella figura di sopra.

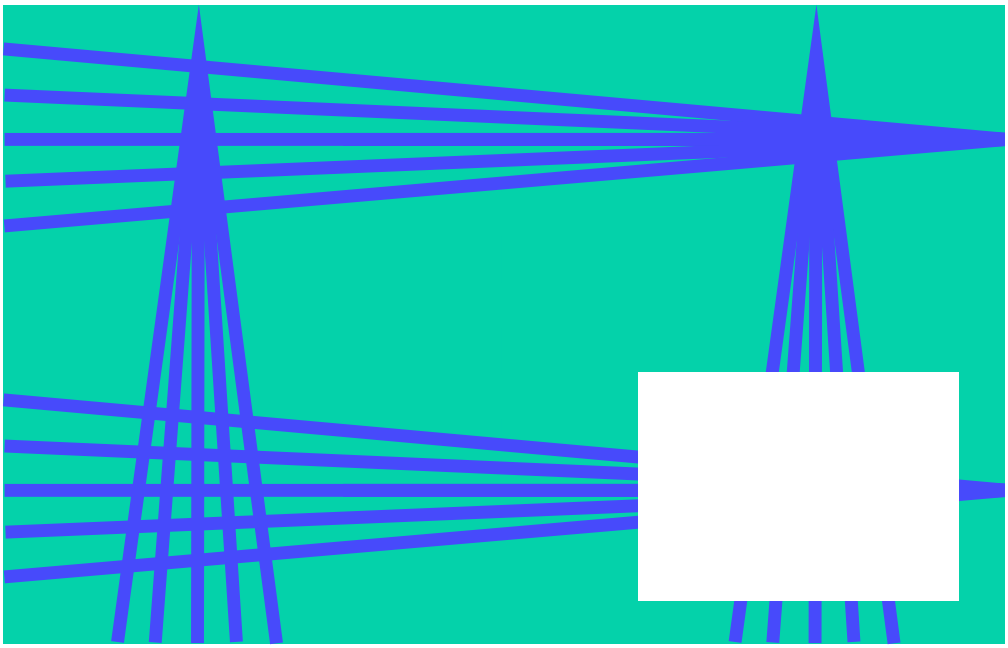

5)

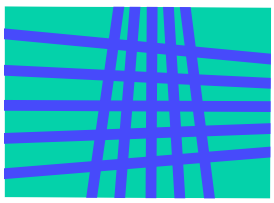

Cerchia il pezzo mancante da inserire nella figura di sopra.

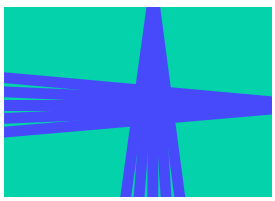

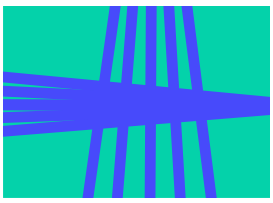

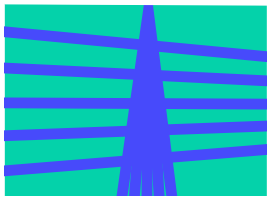

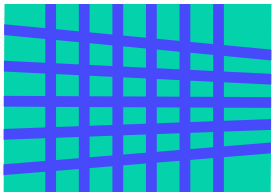

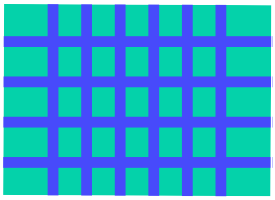

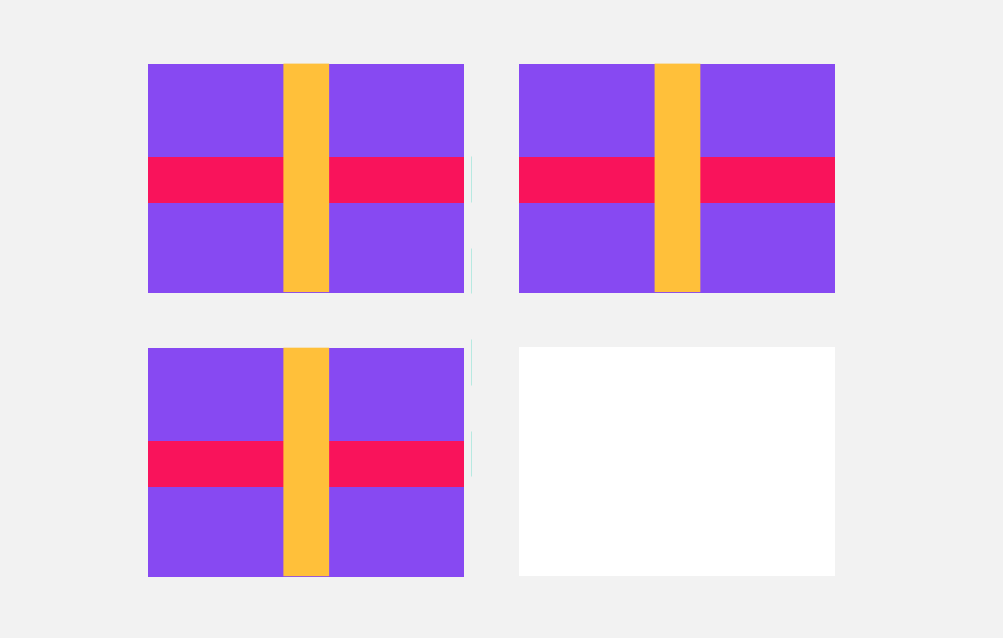

6)

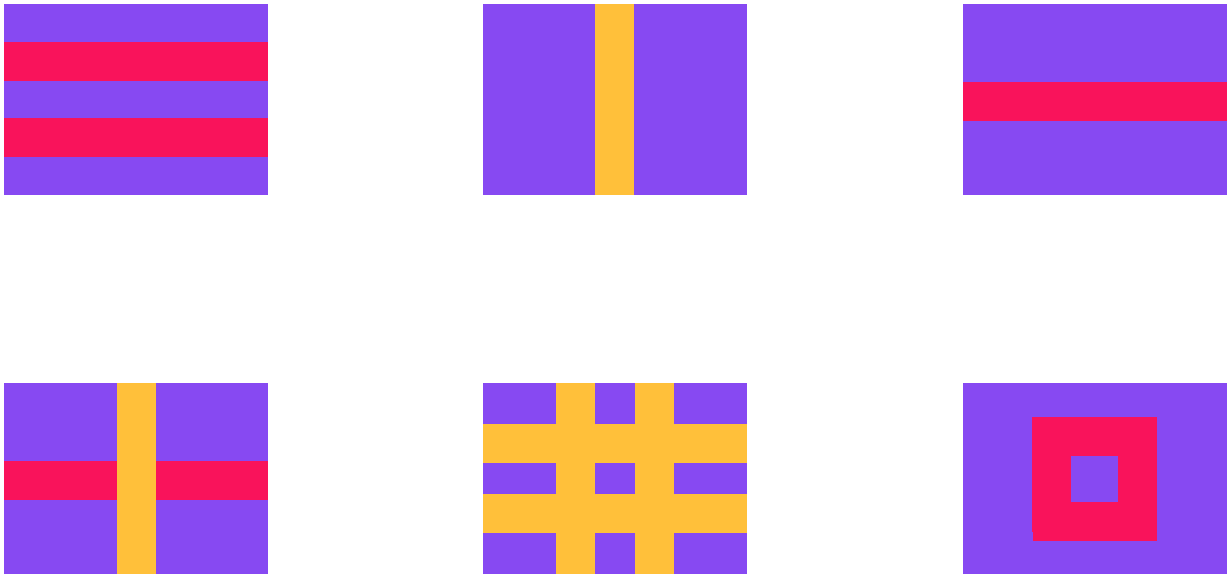

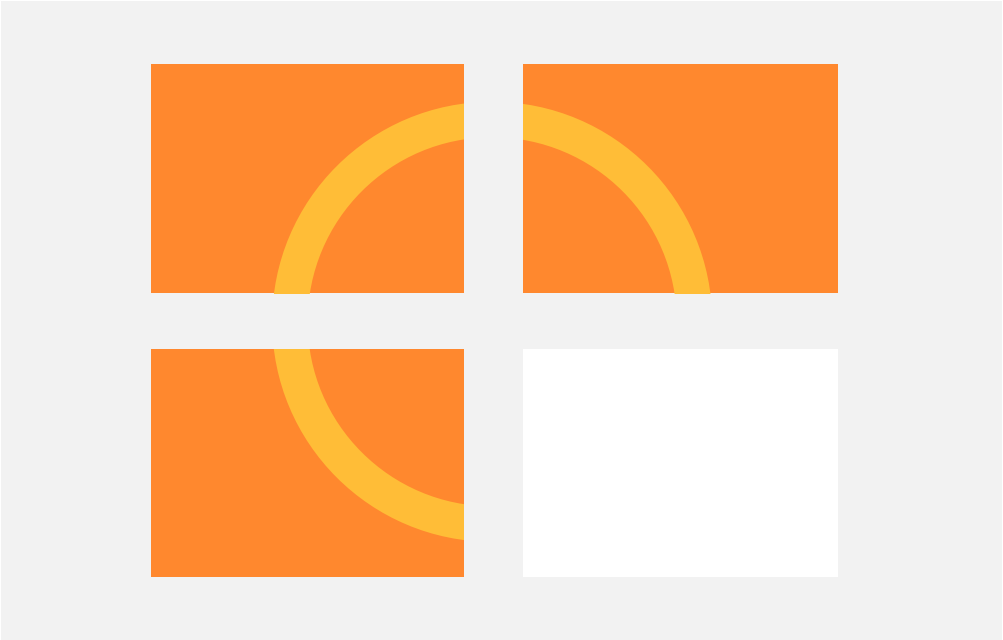

Cerchia il pezzo mancante da inserire nella figura di sopra.

7)

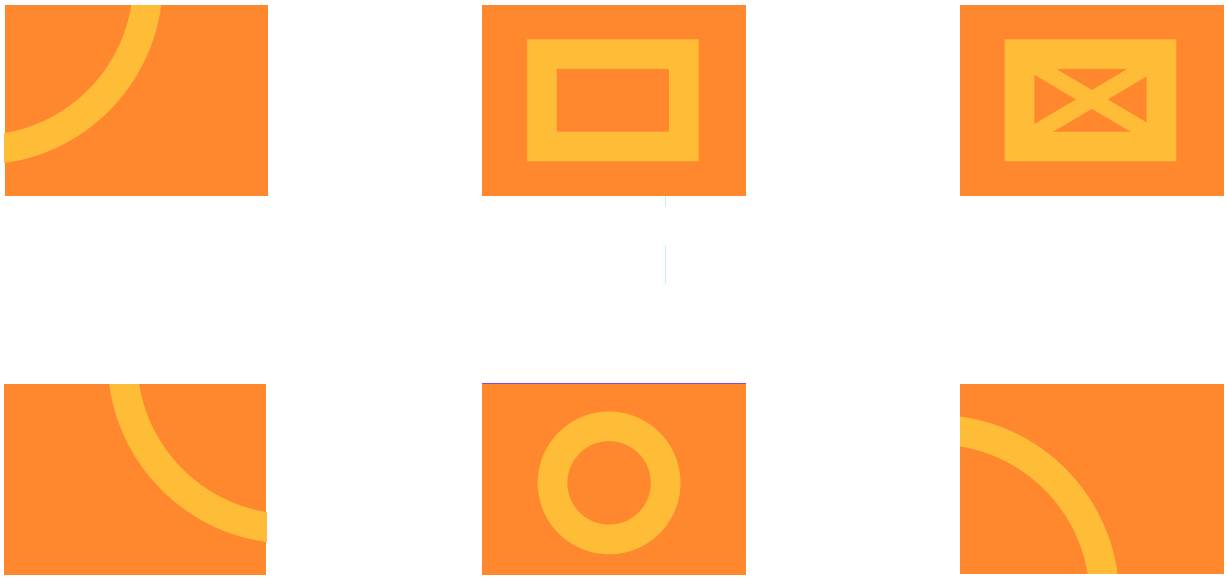

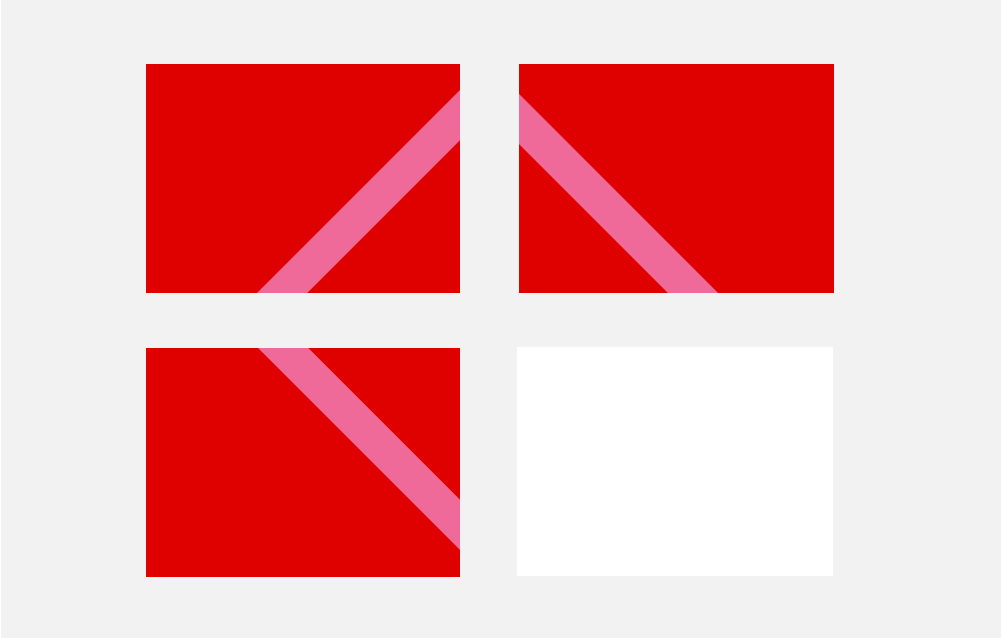

Cerchia il pezzo mancante da inserire nella figura di sopra.

8)

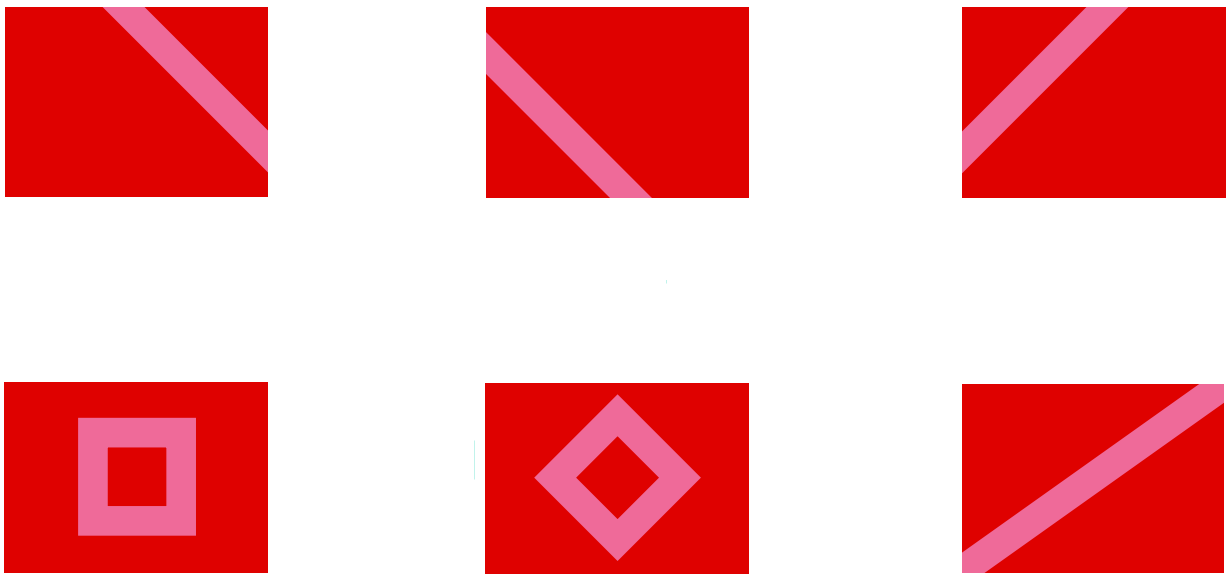

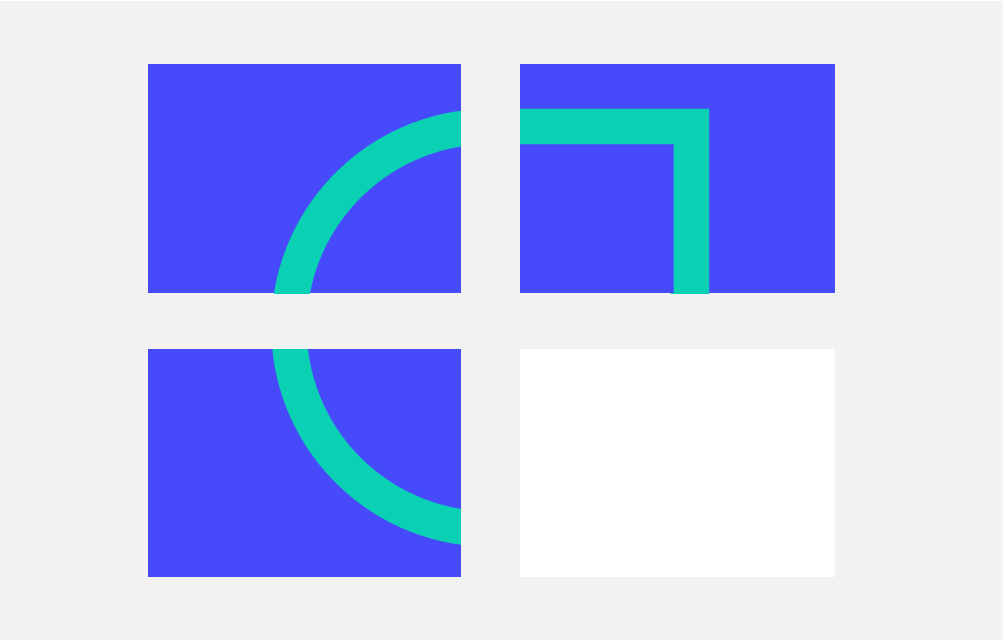

Cerchia il pezzo mancante da inserire nella figura di sopra.

9)

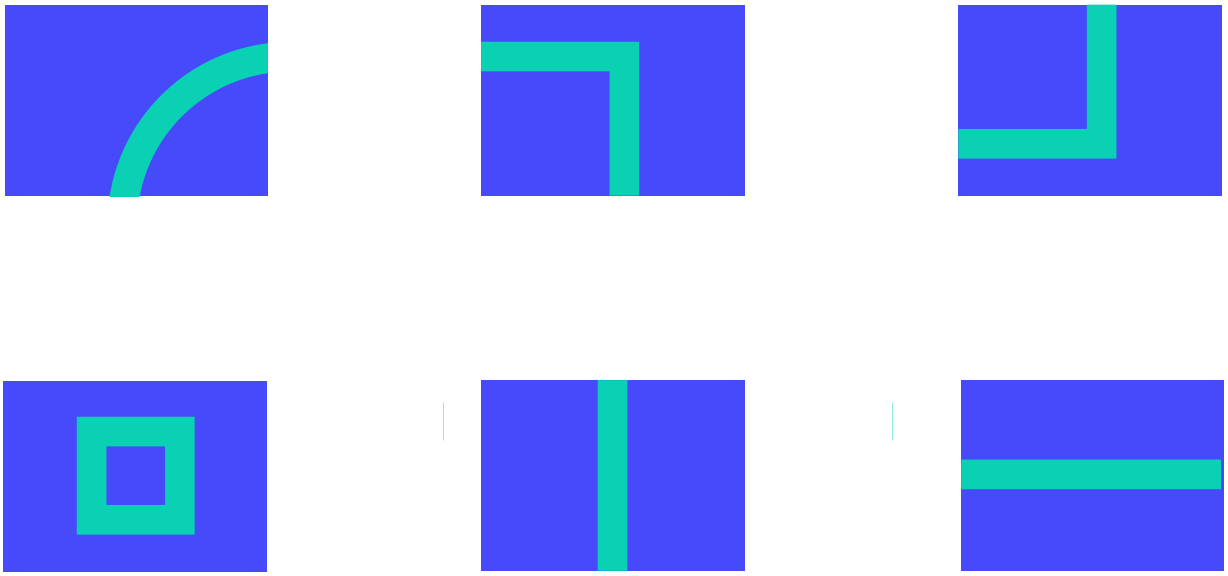

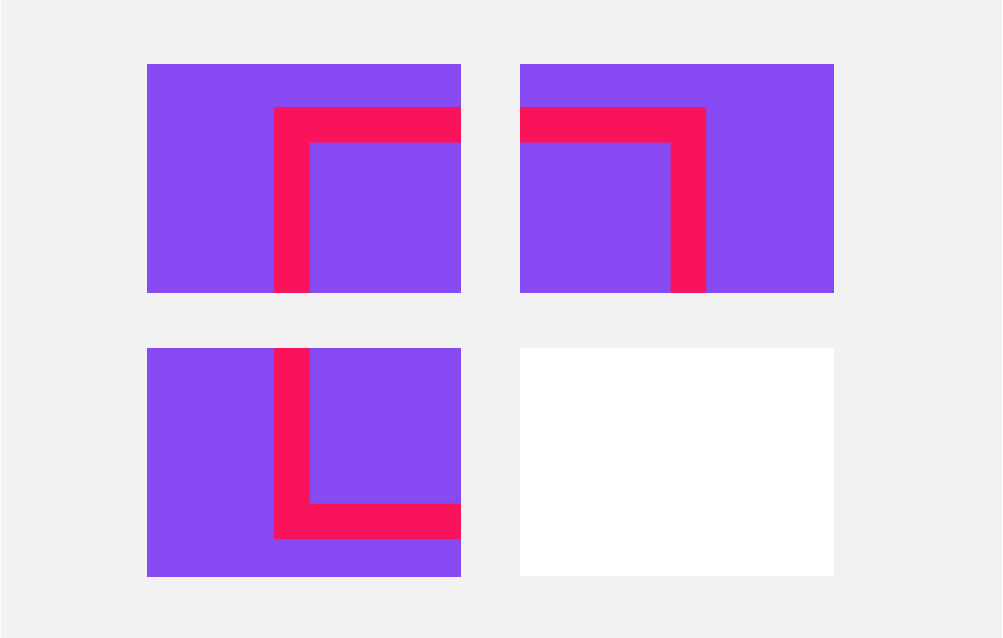

Cerchia il pezzo mancante da inserire nella figura di sopra.

10)

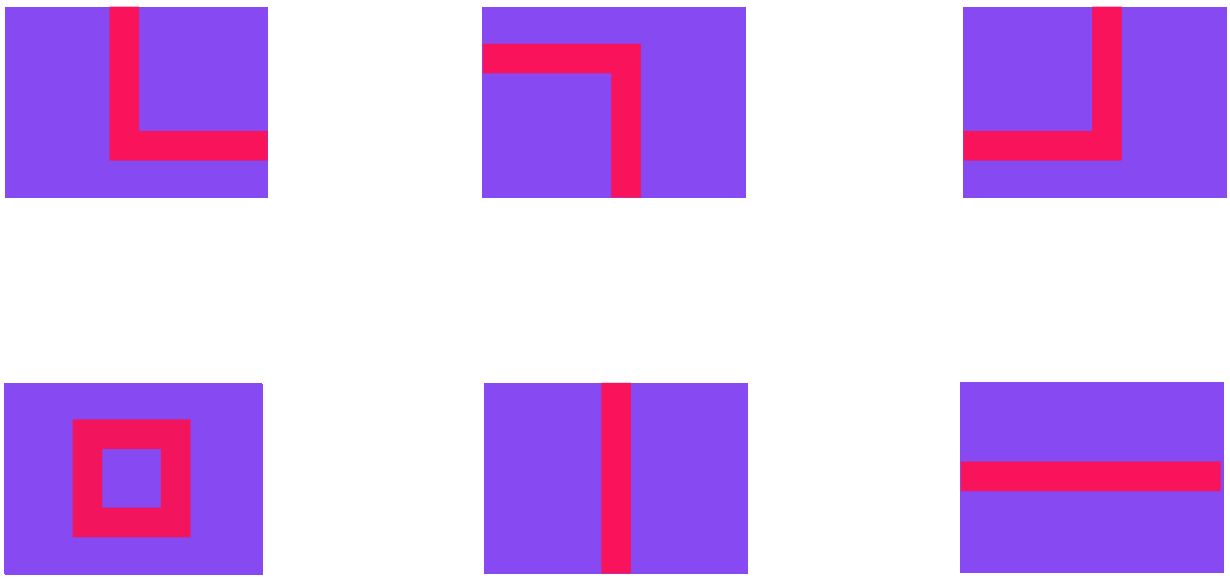

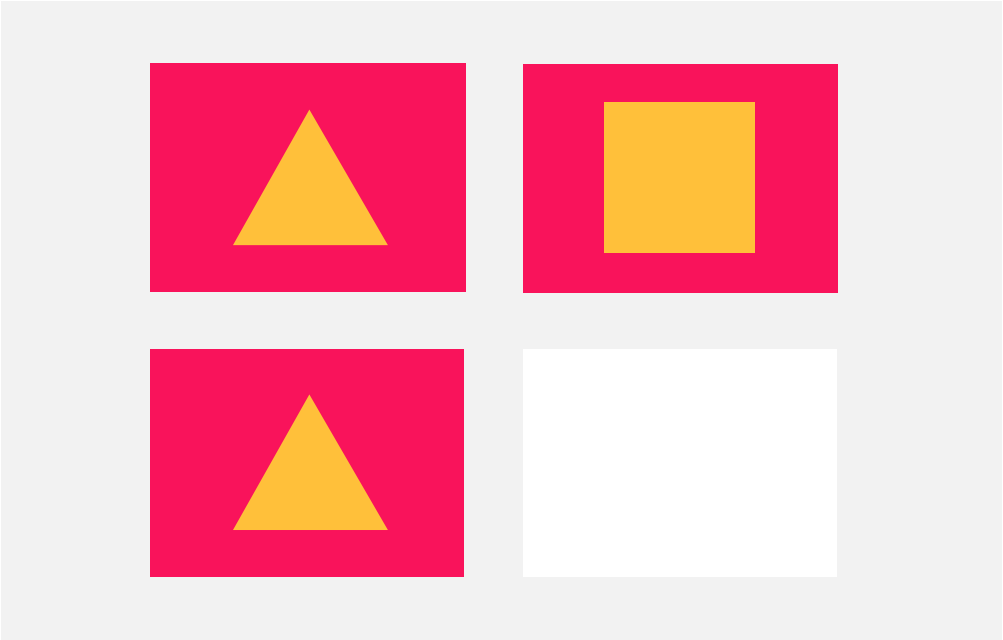

Cerchia il pezzo mancante da inserire nella figura di sopra.

11)

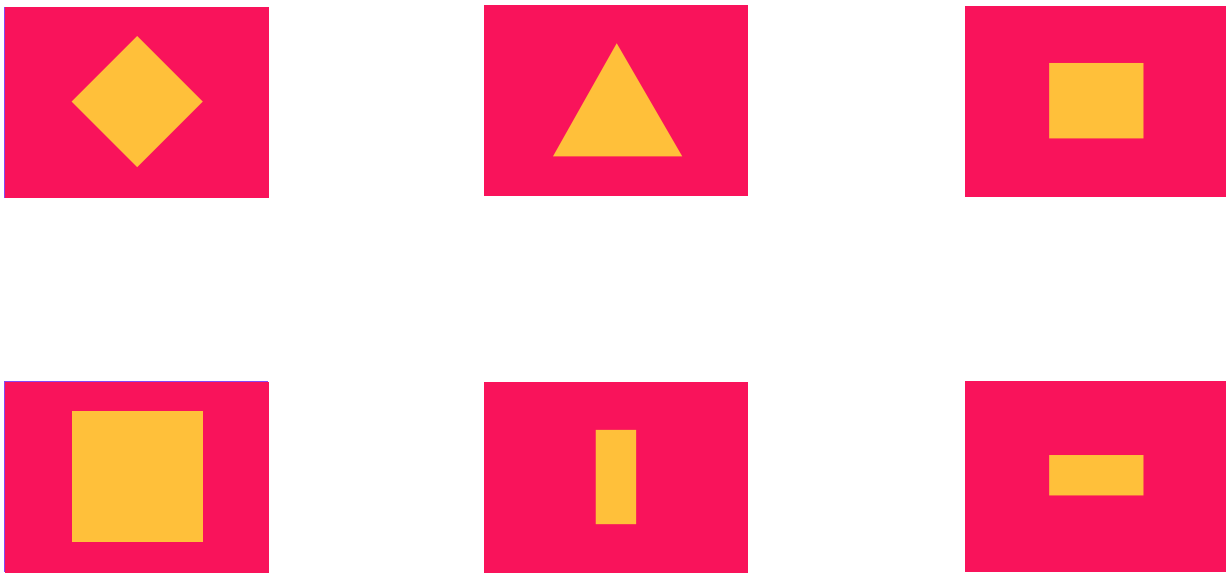

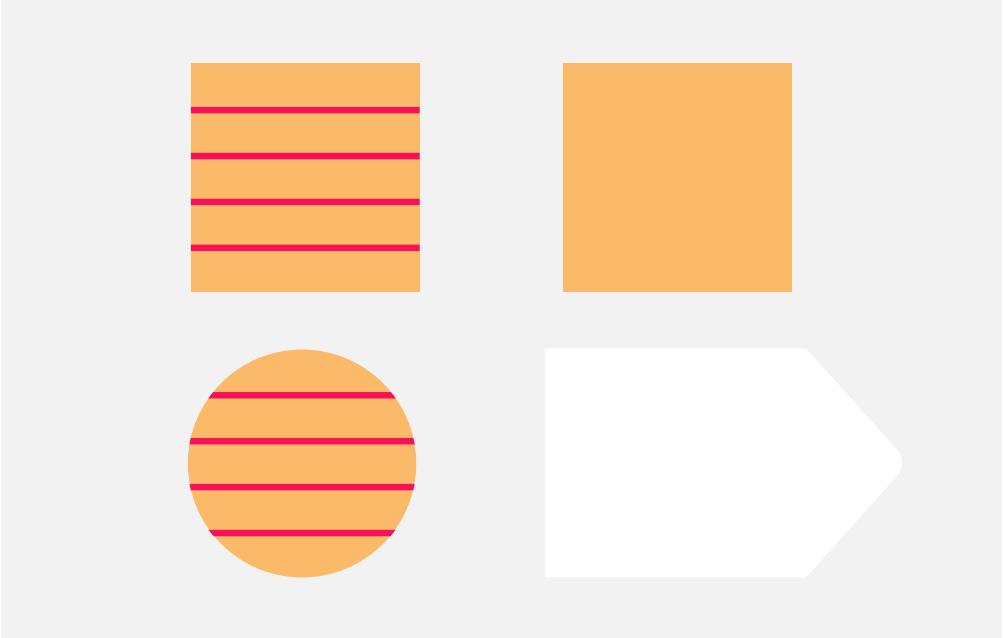

Cerchia il pezzo mancante da inserire nella figura di sopra.

12)

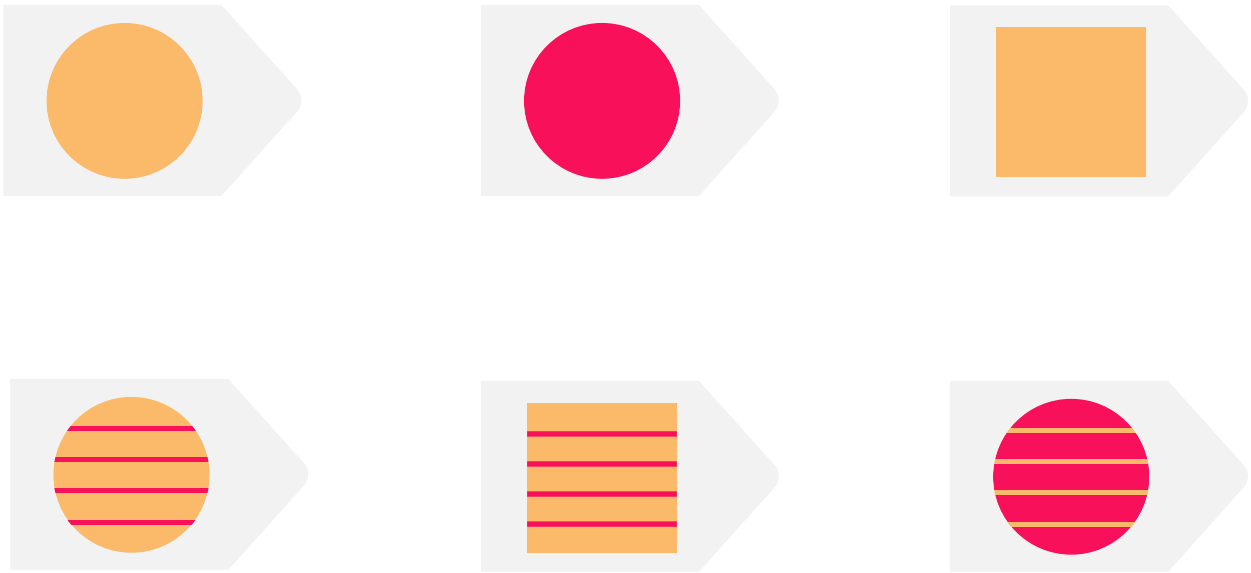

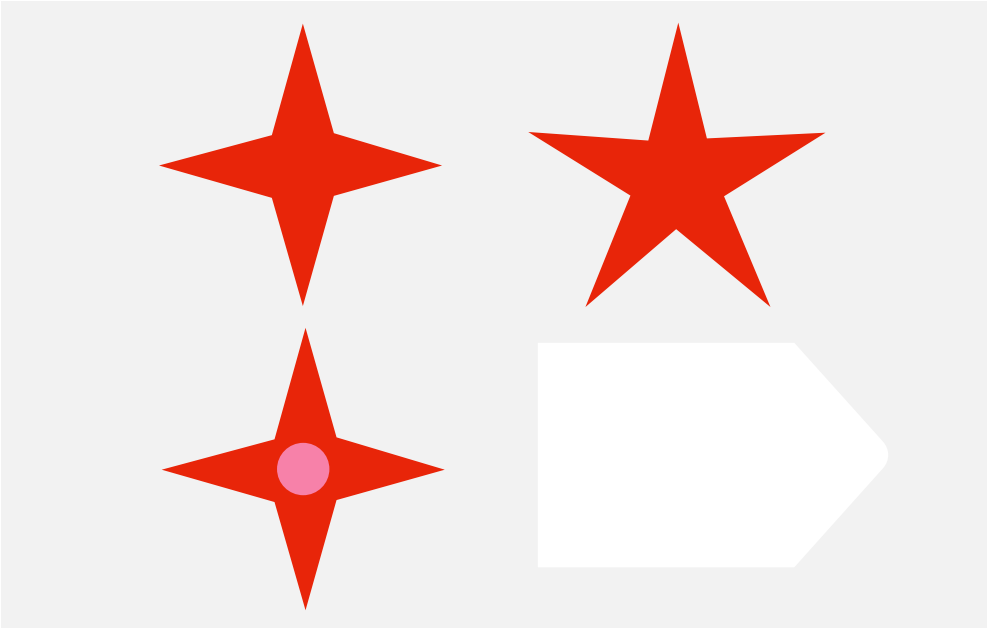

Cerchia il pezzo mancante da inserire nella figura di sopra.

13)

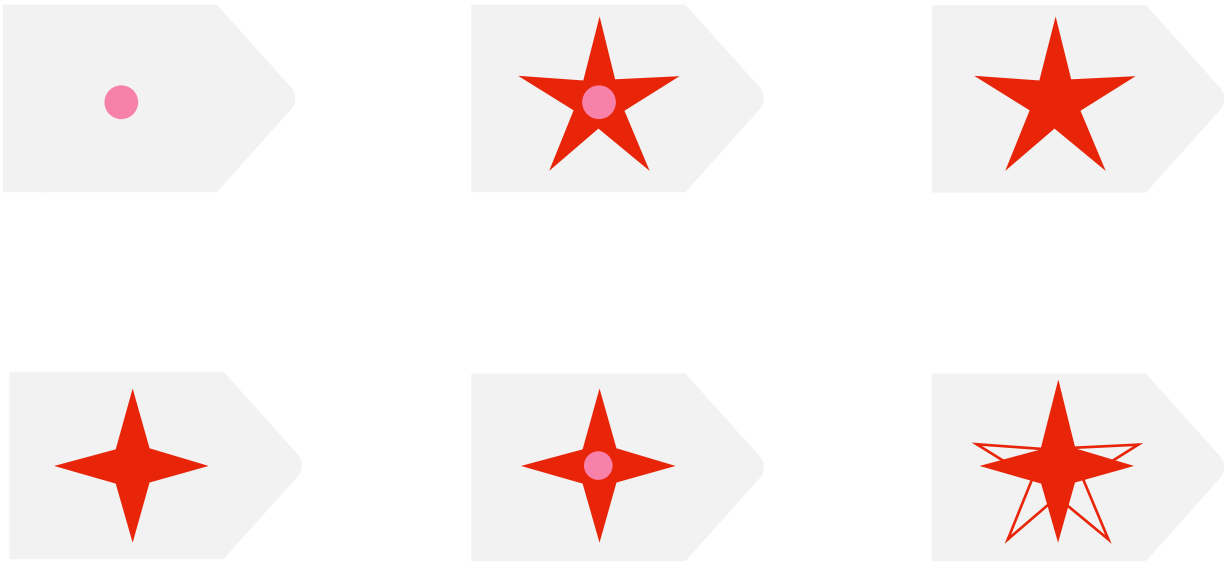

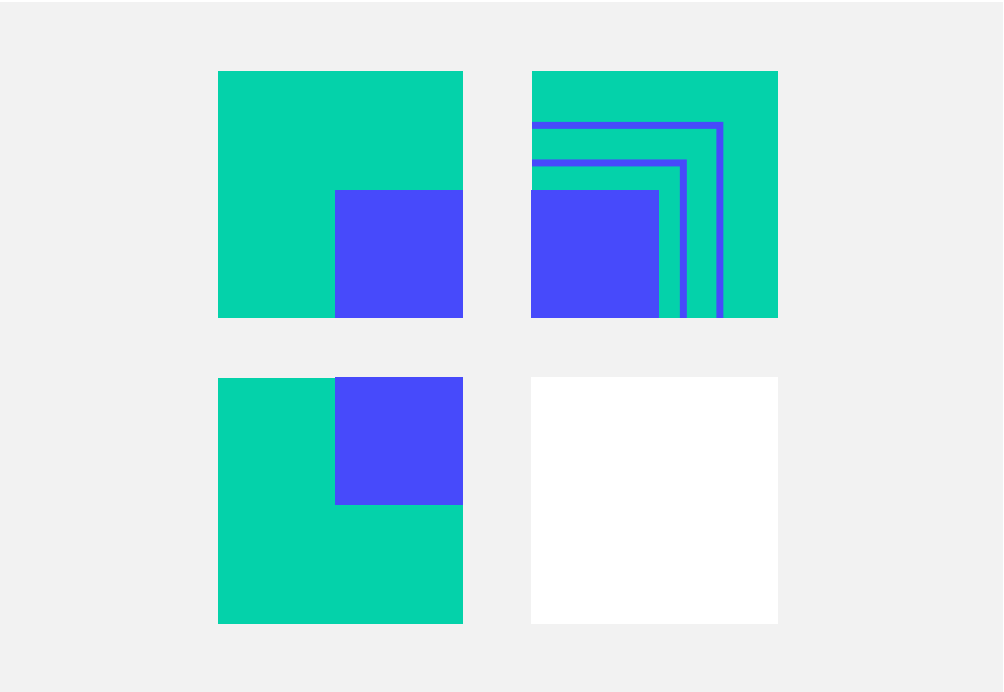

Cerchia il pezzo mancante da inserire nella figura di sopra.

14)

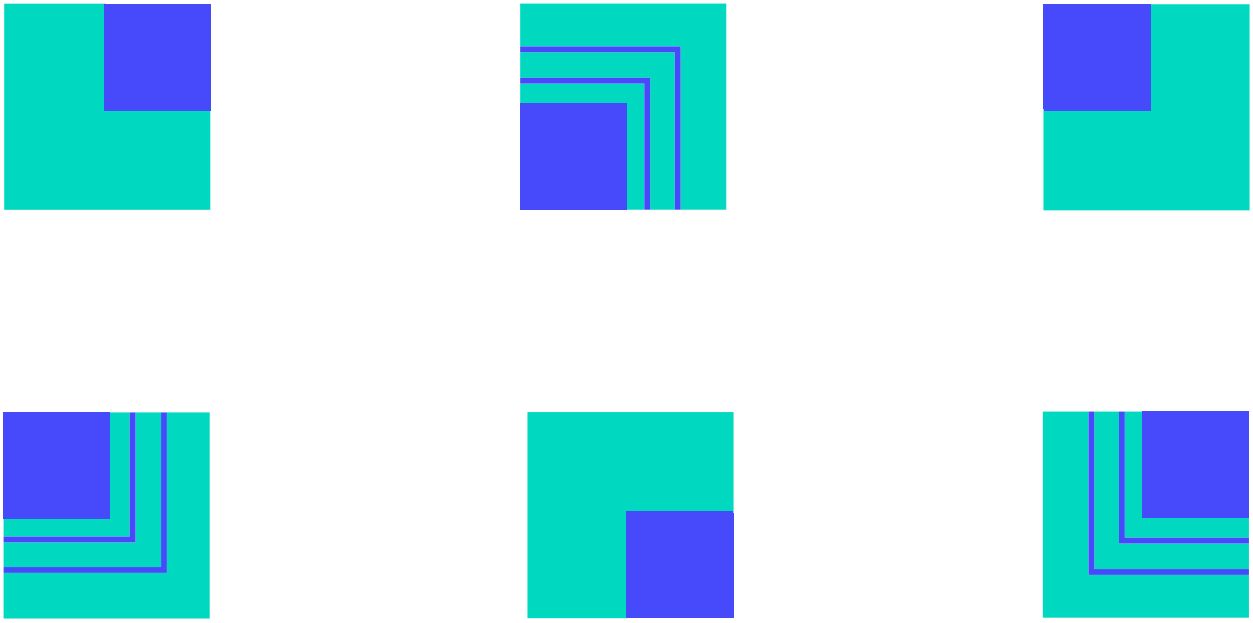

Cerchia il pezzo mancante da inserire nella figura di sopra.

15) Laura ha 9 bastoncini di diversa lunghezza. Taglia a metà il bastoncino piu' lungo.
Quanti bastoncini ha ora Laura?

- [ ] 8
- [ ] 10
- [ ] 11

---

16)

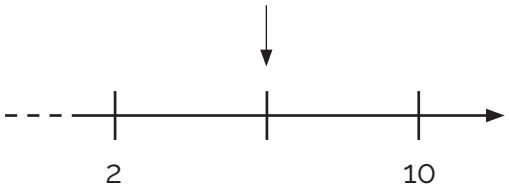

Osserva la retta dei numeri.

Quale numero si trova a metà tra 2 e 10, nel posto indicato dalla freccia?

- [ ] 3
- [ ] 5
- [ ] 6

---

17) Rita ha fatto la seguente sottrazione: 76 - 52 = 24
Quale di queste addizioni permette di verificare che il risultato è corretto?

- [ ] 52 + 76
- [ ] 24 + 52
- [ ] 24 + 76

18)

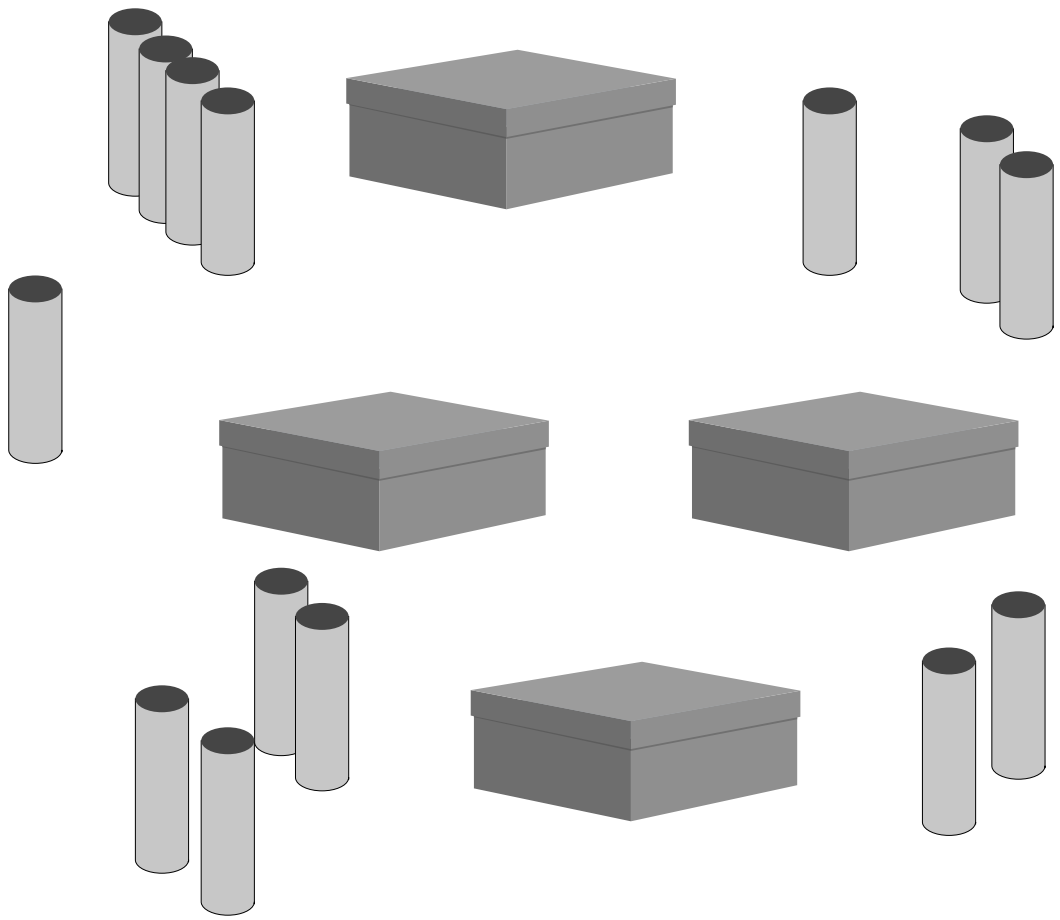

Nella classe di Rita, i bambini vogliono costruire dei castelli di cartone.

Per costruire un castello occorrono:
- una scatola da scarpe
- 4 rotoli di cartone

Hanno a disposizione questo materiale:

Quanti castelli possono costruire al massimo?

Risposta: ..... castelli